Quarter past and quarter to

1

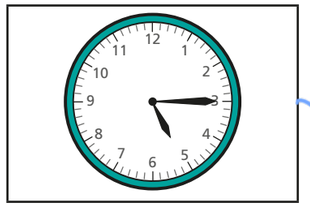

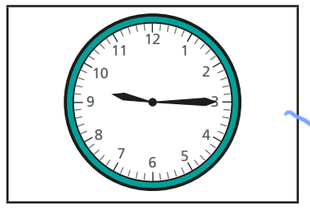

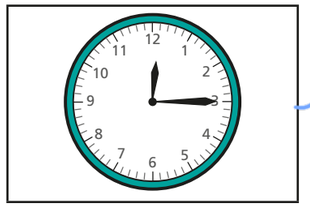

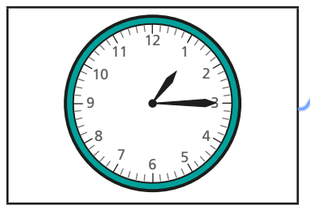

Match the clocks to the times.

quarter past 1

quarter past 12

quarter past 9

quarter past 5

Complete the sentence.

At quarter past, the minute hand points to 3

2

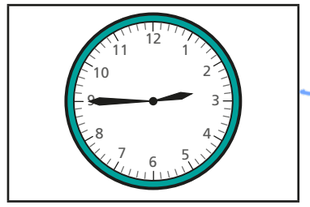

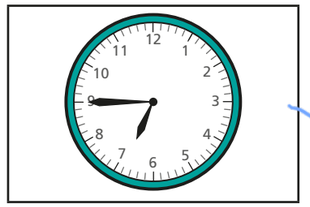

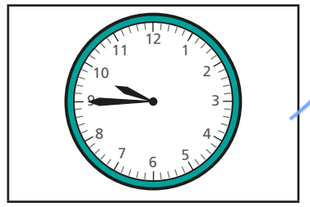

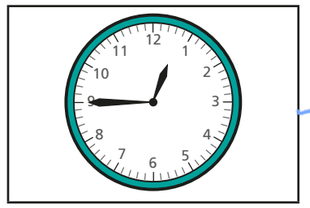

Match the clocks to the times.

quarter to 10

quarter to 1

quarter to 7

quarter to 3

Complete the sentence.

At quarter to, the minute hand points to 9

© White Rose Maths 2020

3 Write the time shown on each clock.

Use the word bank to help you.

quarter to | quarter past

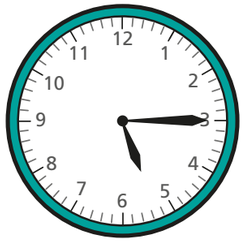

quarter past 5

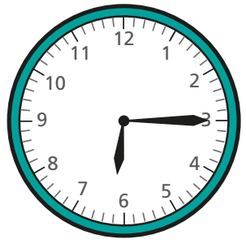

quarter past 6

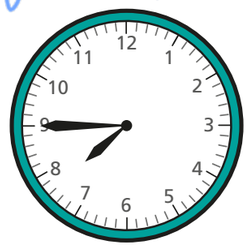

quarter to 8

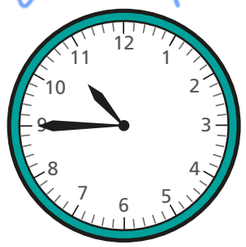

quarter to 11

4 Draw hands to show the time on each clock.

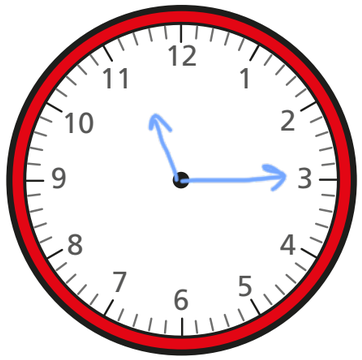

quarter past 11

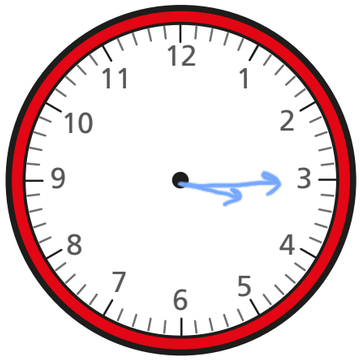

quarter past 3

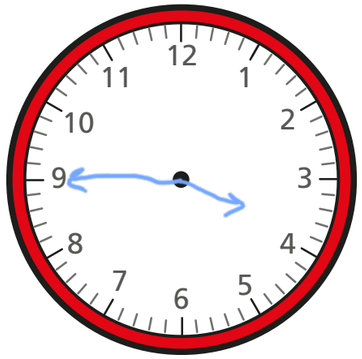

quarter to 4

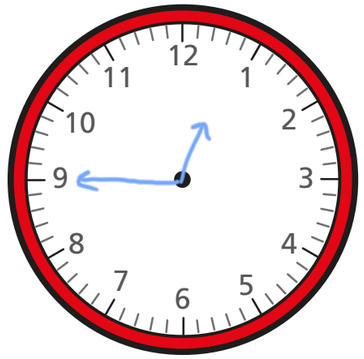

quarter to 1

5 The clocks have no numerals.

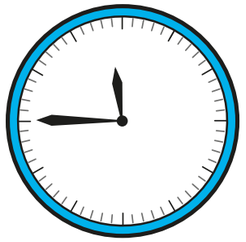

quarter to 12

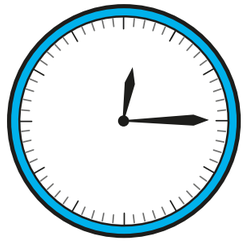

quarter past 12

a)

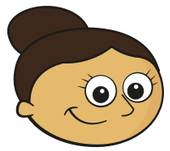

You can still work out what time they show.

Why does Dora think this?

b) Write what time each clock shows.

© White Rose Maths 2020