Volume – counting cubes

1

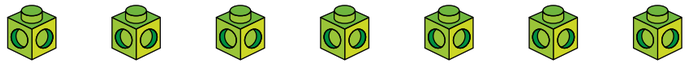

Use seven cubes to make three different shapes.

Each shape must use all the cubes.

2 How many cubes are needed to make each shape?

There are no hidden cubes.

a)

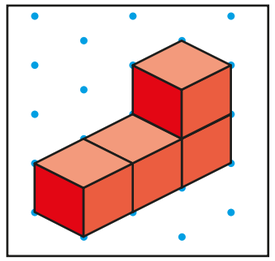

☐ cubes

c)

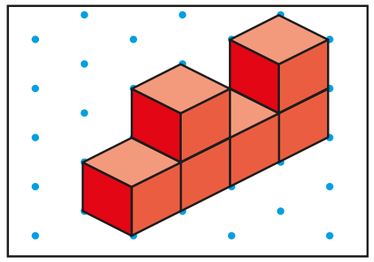

☐ cubes

b)

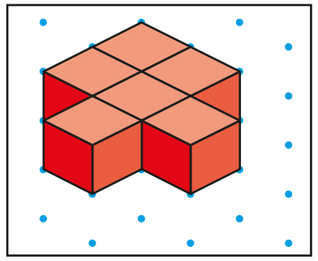

☐ cubes

d)

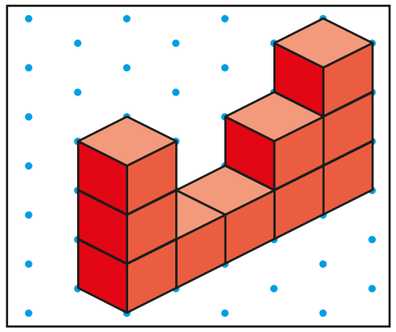

☐ cubes

3 How many cubes are needed to make the following shapes?

a)

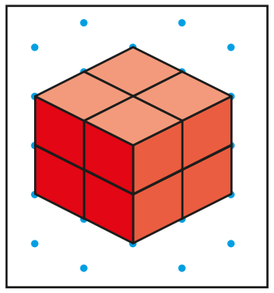

☐ cubes

d)

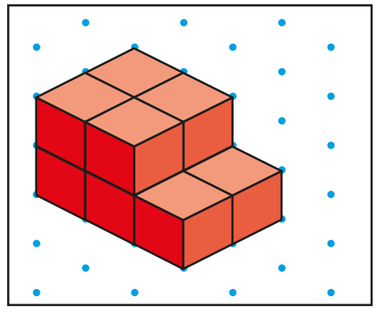

☐ cubes

b)

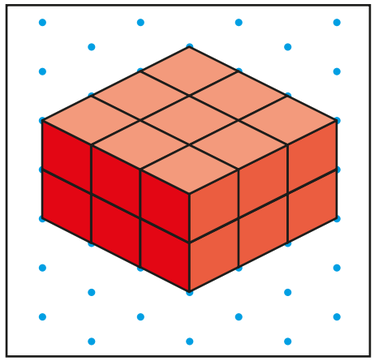

☐ cubes

e)

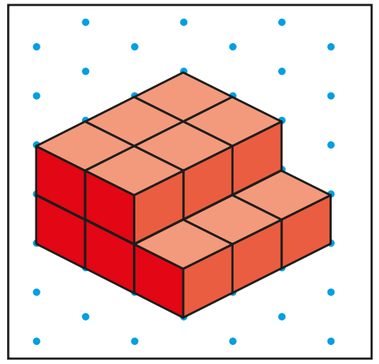

☐ cubes

c)

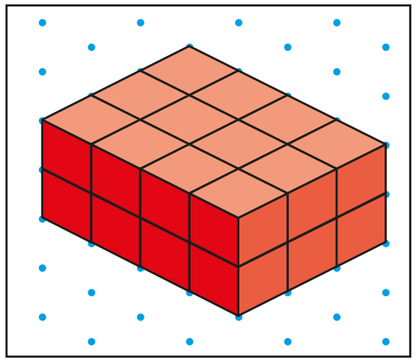

☐ cubes

Discuss the method you used with a partner.

© White Rose Maths 2019

4

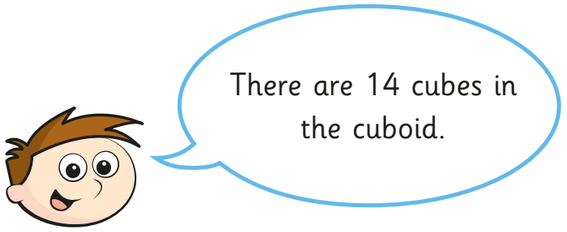

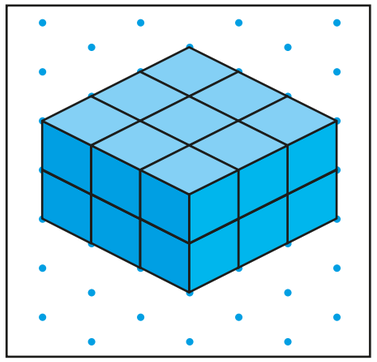

Explain Teddy's mistake.

_____

_____

5 If one cube is worth 1 cm^3, what are the volumes of the shapes?

a)

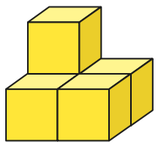

volume = ☐ cm^3

b)

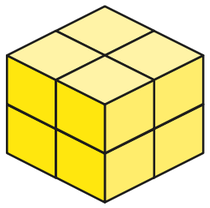

volume = ☐ cm^3

c)

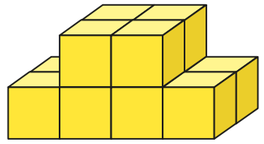

volume = ☐ cm^3

d)

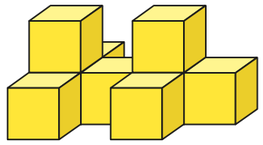

volume = ☐ cm^3

6 Here are two cuboids made of 1 cm^3 cubes.

A

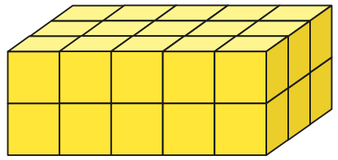

B

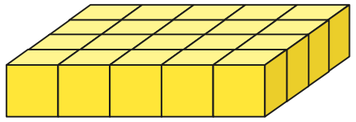

Which shape has the greater volume? _____

Show all your working to prove your answer.

7

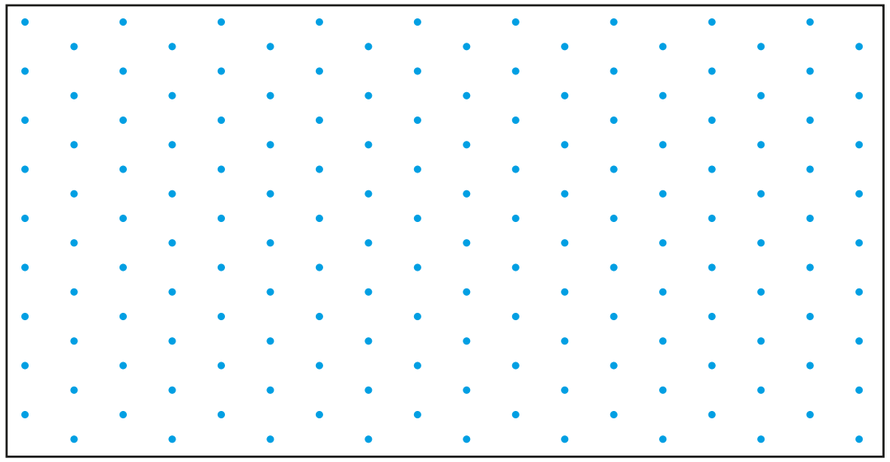

A shape has a volume of 24 cm^3

Make two possible shapes from cubes and then draw them.

© White Rose Maths 2019